RAINBOW INTERVALS

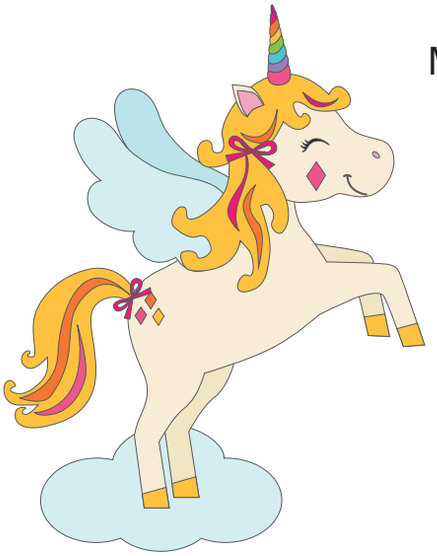

Melodic and Harmonic Intervals

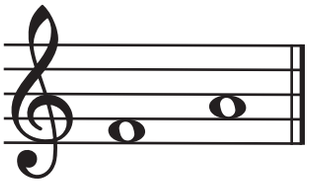

melodic

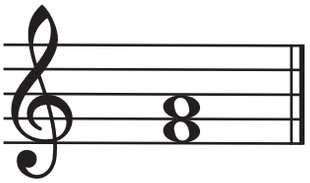

harmonic

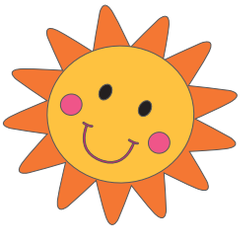

1. Name the size of each of the harmonic and melodic intervals.

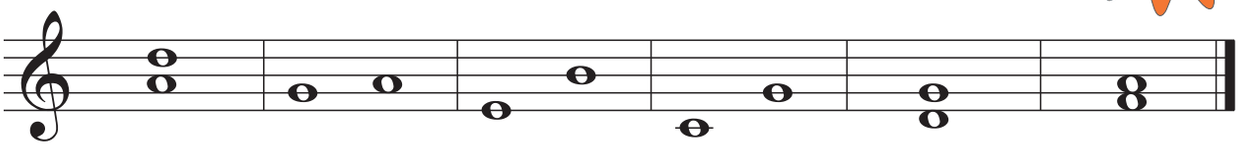

_____ _____ _____ _____ _____ _____

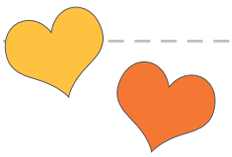

2.

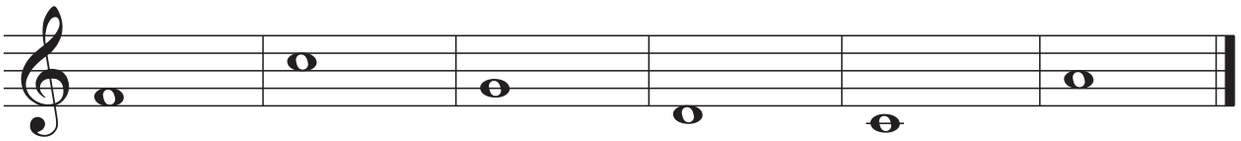

Write the following melodic intervals above the given note.

5 **1** **4** **3** **5** **3**

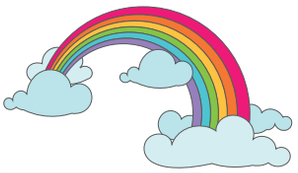

3.

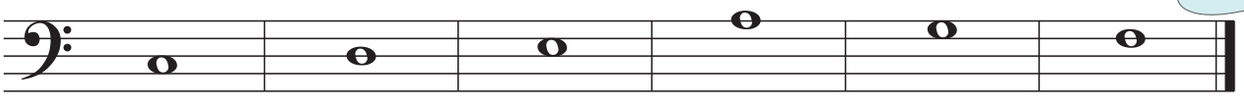

Write the following harmonic intervals above the given note.

5 **3** **2** **2** **4** **5**

Copyright © 2020 by Start Piano Studio
All Rights Reserved