Note Study

Treble Ledger Notes Superpower

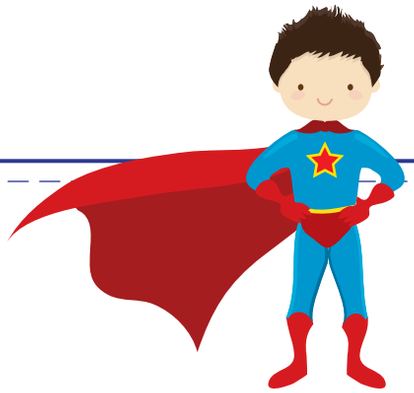

1.

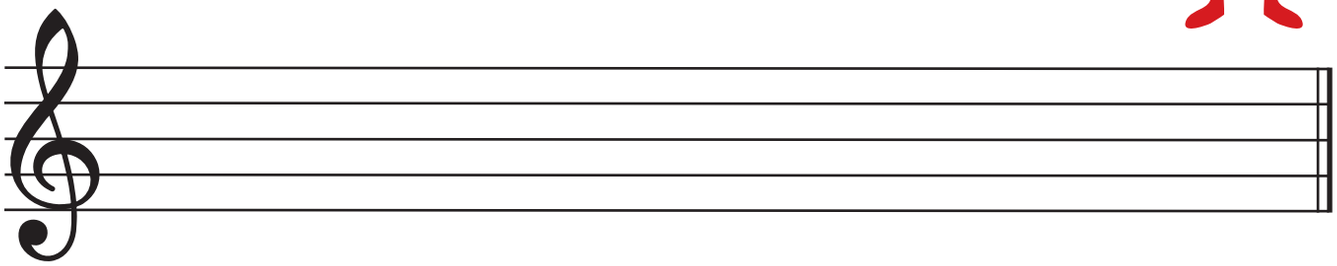

Draw the following ledger line notes above the staff.

C A E B E D

2.

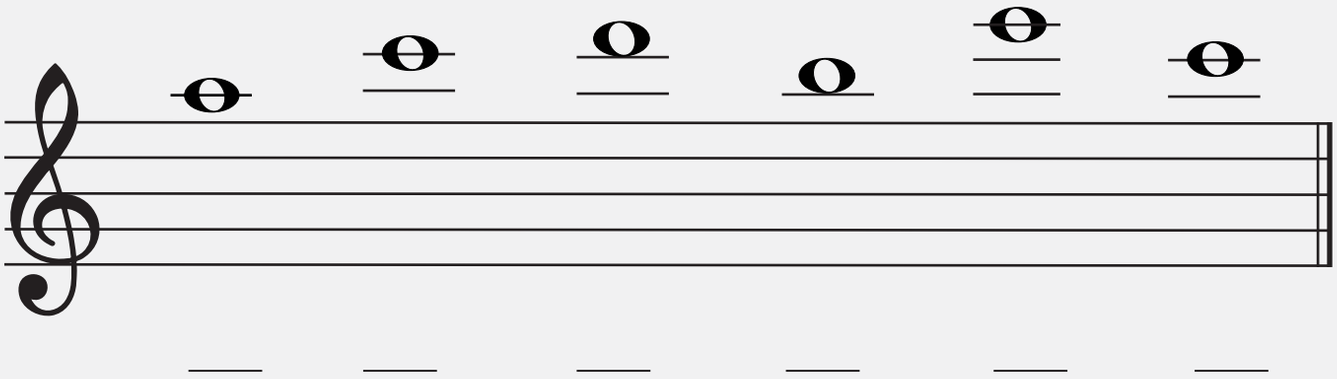

Name the following notes.

3.

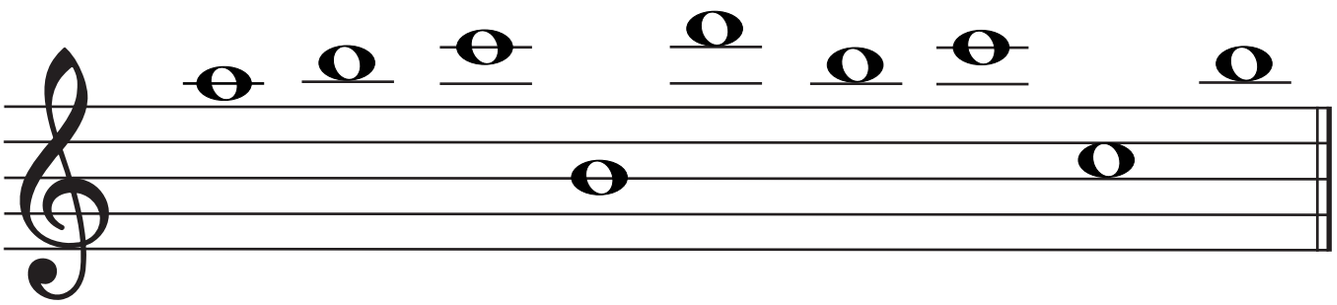

Find and circle all Cs in **yellow** and all Bs in **orange**.

Copyright © 2018 Start Piano Studio
All Rights Reserved